Busy Bag

Addition to 5 and to 10 Building Bricks

Can you choose a card? What colour bricks do you need?

Can you build the 2 towers on the card?

How many bricks are there in each tower?

Can you put your 2 towers together?

How many bricks do you have in total?

REGENT STUDIES
Focused education on life's walk!
www.regentstudies.com

Busy Bag

Addition to 5 and to 10 Building Bricks

Can you choose a card? What colour bricks do you need?

Can you build the 2 towers on the card?

How many bricks are there in each tower?

Can you put your 2 towers together?

How many bricks do you have in total?

Busy Bag

Addition to 5 and to 10 Building Bricks

Can you choose a card? What colour bricks do you need?

Can you build the 2 towers on the card?

How many bricks are there in each tower?

Can you put your 2 towers together?

How many bricks do you have in total?

REGENT STUDIES
Focused education on life's walk!
www.regentstudies.com

Addition to 5 and to 10 Building Brick Cards

Challenge Cards

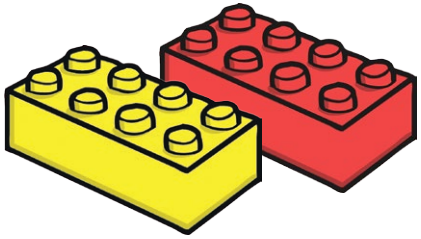

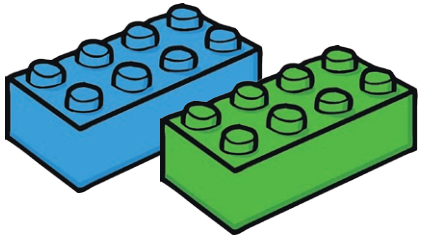

Addition to 5 and to 10 Building Brick Cards

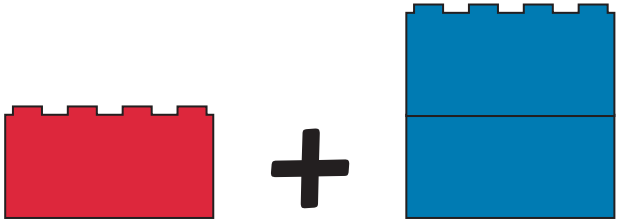

1 + 2 =

Addition to 5 and to 10 Building Brick Cards

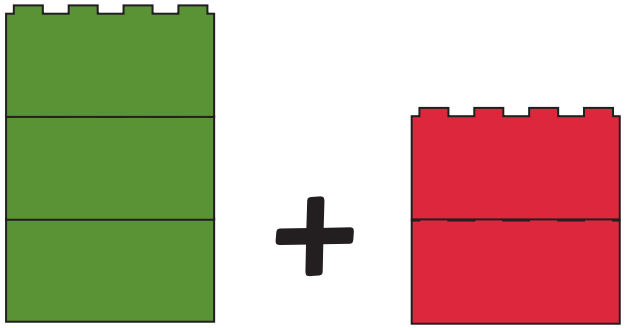

3 + 2 =

Addition to 5 and to 10 Building Brick Cards

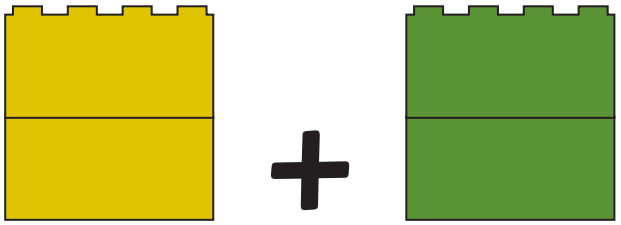

2 + 2 =

REGENT STUDIES
Focused education on life's walk!
www.regentstudies.com

Addition to 5 and to 10 Building Brick Cards

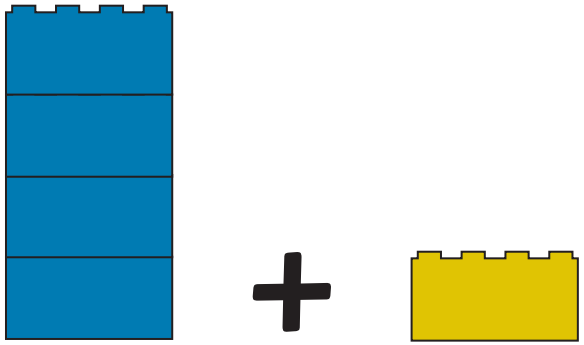

4 + 1 =

Addition to 5 and to 10 Building Brick Cards

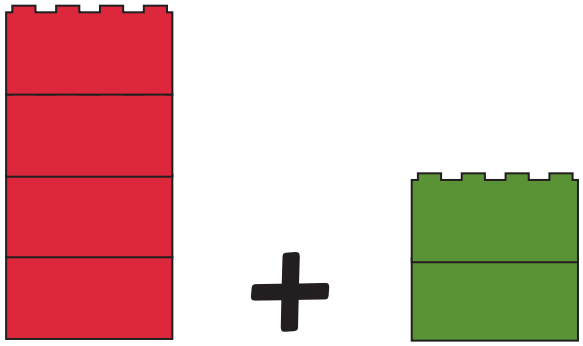

4 + 2 =

Addition to 5 and to 10 Building Brick Cards

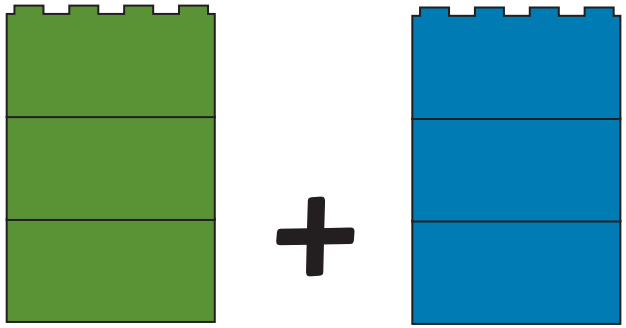

3 + 3 =

Addition to 5 and to 10 Building Brick Cards

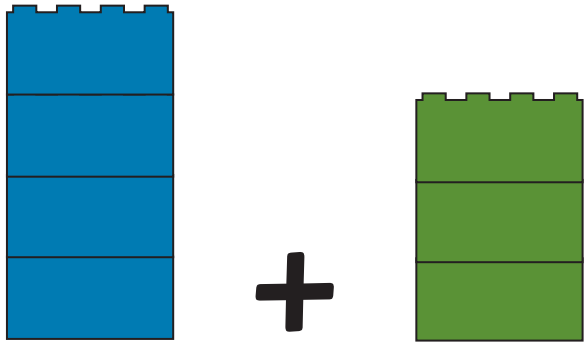

4 + 3 =

REGENT STUDIES
Focused education on life's walk!
www.regentstudies.com

Addition to 5 and to 10 Building Brick Cards

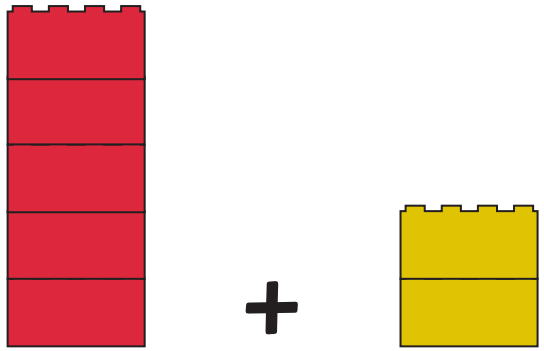

5 + 2 =

Addition to 5 and to 10 Building Brick Cards

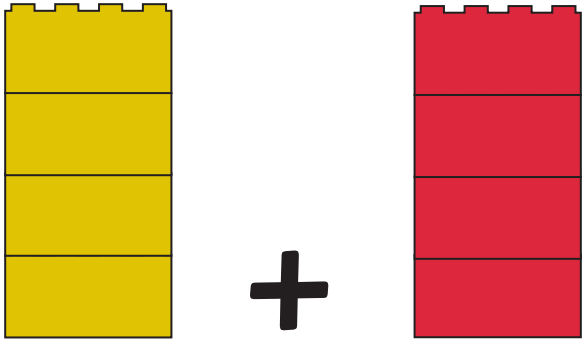

4 + 4 =

Addition to 5 and to 10 Building Brick Cards

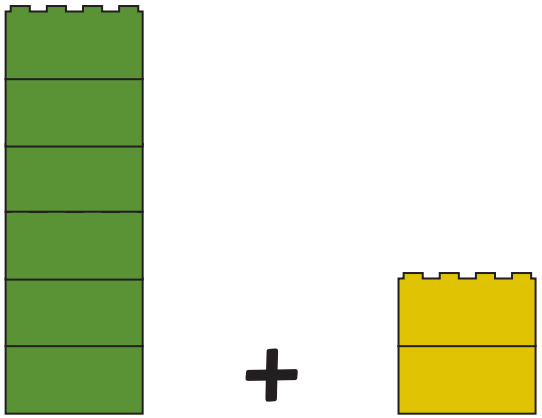

6 + 2 =

Addition to 5 and to 10 Building Brick Cards

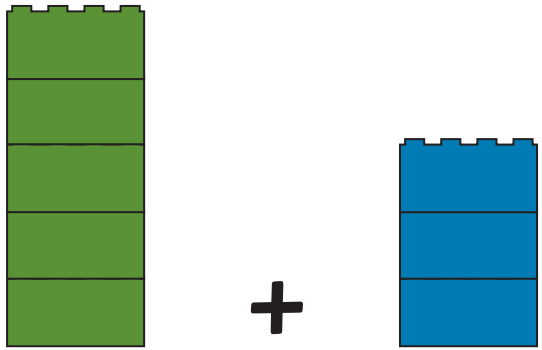

5 + 3 =

REGENT STUDIES
Focused education on life's walk!
www.regentstudies.com

Addition to 5 and to 10 Building Brick Cards

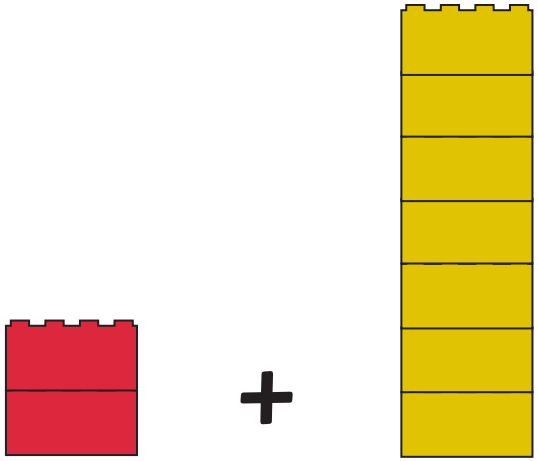

2 + 7 =

Addition to 5 and to 10 Building Brick Cards

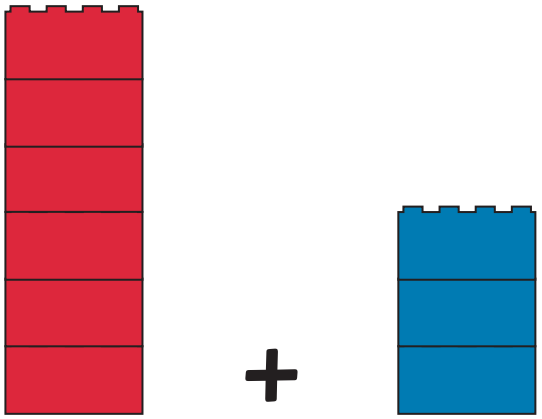

6 + 3 =

Addition to 5 and to 10 Building Brick Cards

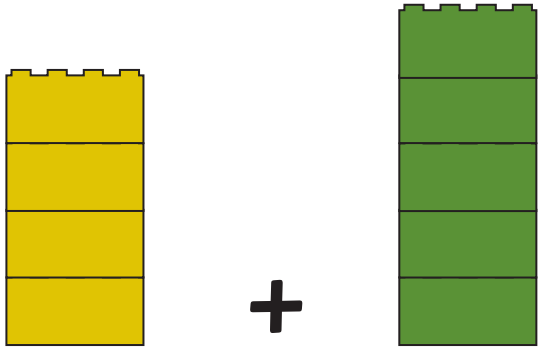

4 + 5 =

Addition to 5 and to 10 Building Brick Cards

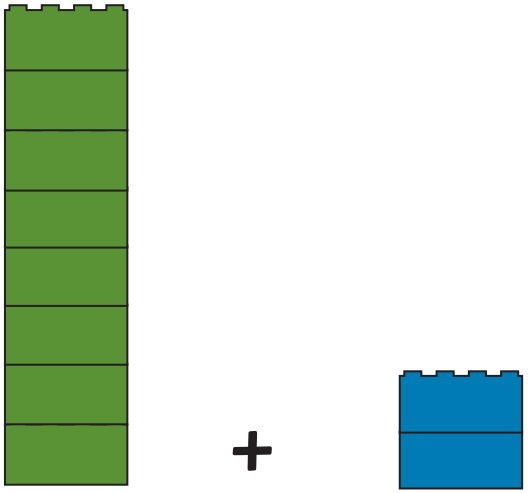

8 + 2 =

REGENT STUDIES
Focused education on life's walk!
www.regentstudies.com

Addition to 5 and to 10 Building Brick Cards

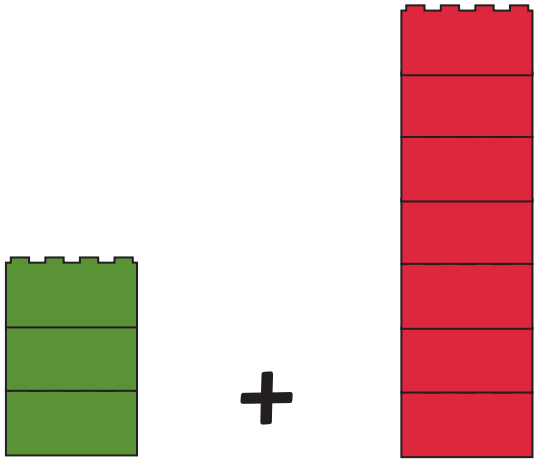

3 + 7 =

Addition to 5 and to 10 Building Brick Cards

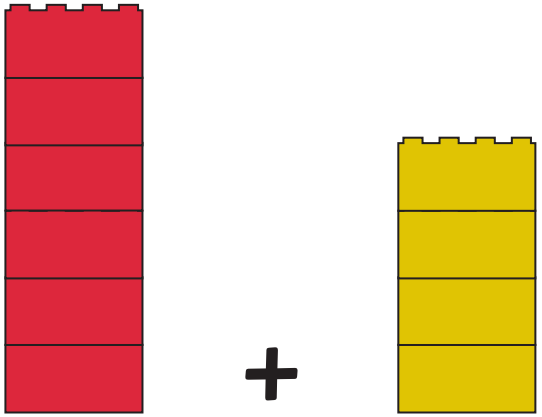

6 + 4 =

Addition to 5 and to 10 Building Brick Cards

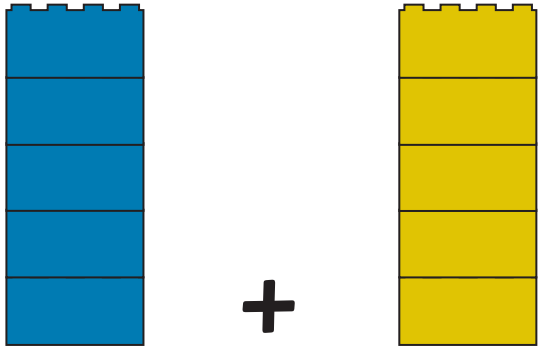

5 + 5 =

REGENT STUDIES
Focused education on life's walk!
www.regentstudies.com